Name: _____ Date: _____

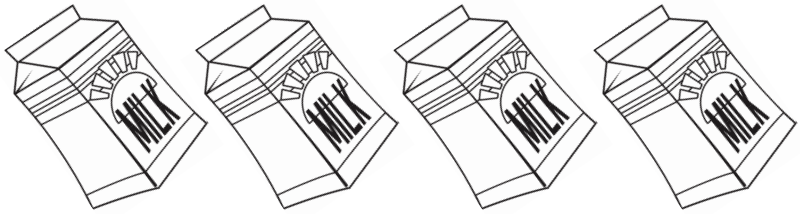

Count the objects
and circle the correct number.

1 2 3 4 5
6 7 8 9 10

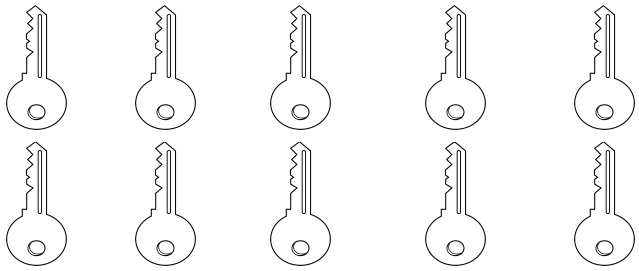

1 2 3 4 5
6 7 8 9 10

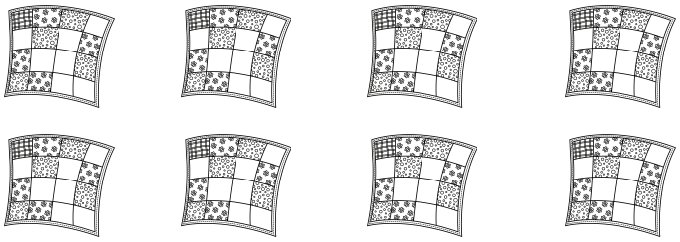

1 2 3 4 5
6 7 8 9 10

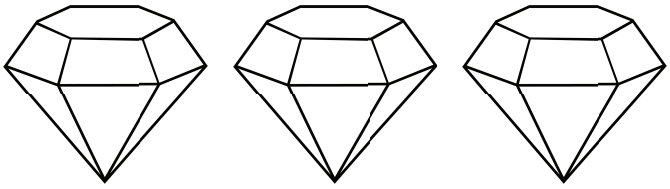

1 2 3 4 5
6 7 8 9 10

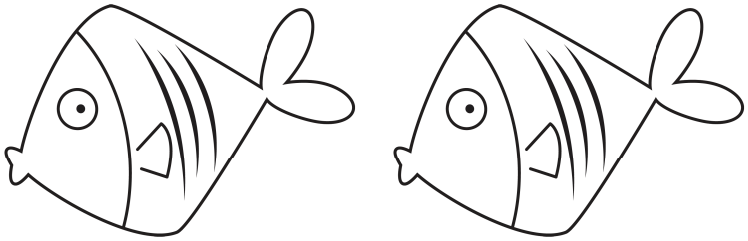

1 2 3 4 5
6 7 8 9 10

Name: _____ Date: _____

Count the objects and circle the correct number.

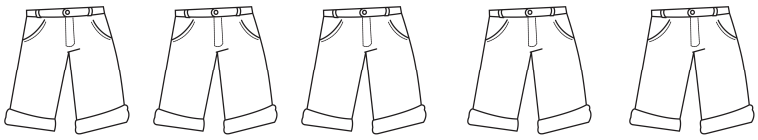

1 2 3 4 5

6 7 8 9 10

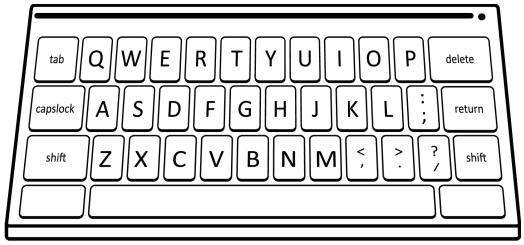

1 2 3 4 5

6 7 8 9 10

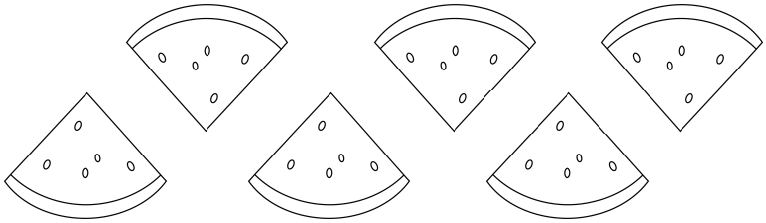

1 2 3 4 5

6 7 8 9 10

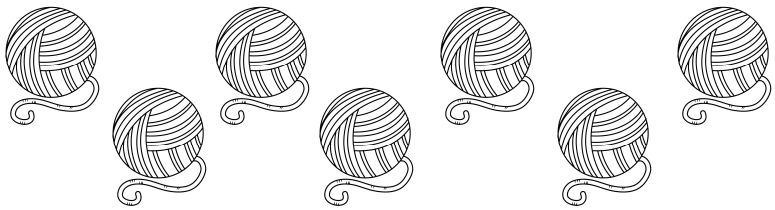

1 2 3 4 5

6 7 8 9 10

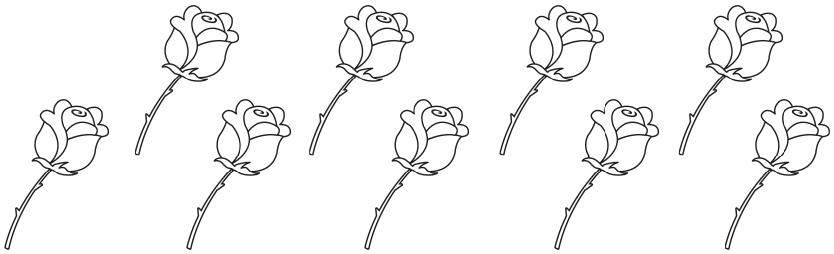

1 2 3 4 5

6 7 8 9 10

Name: _____ Date: _____

Count and match.

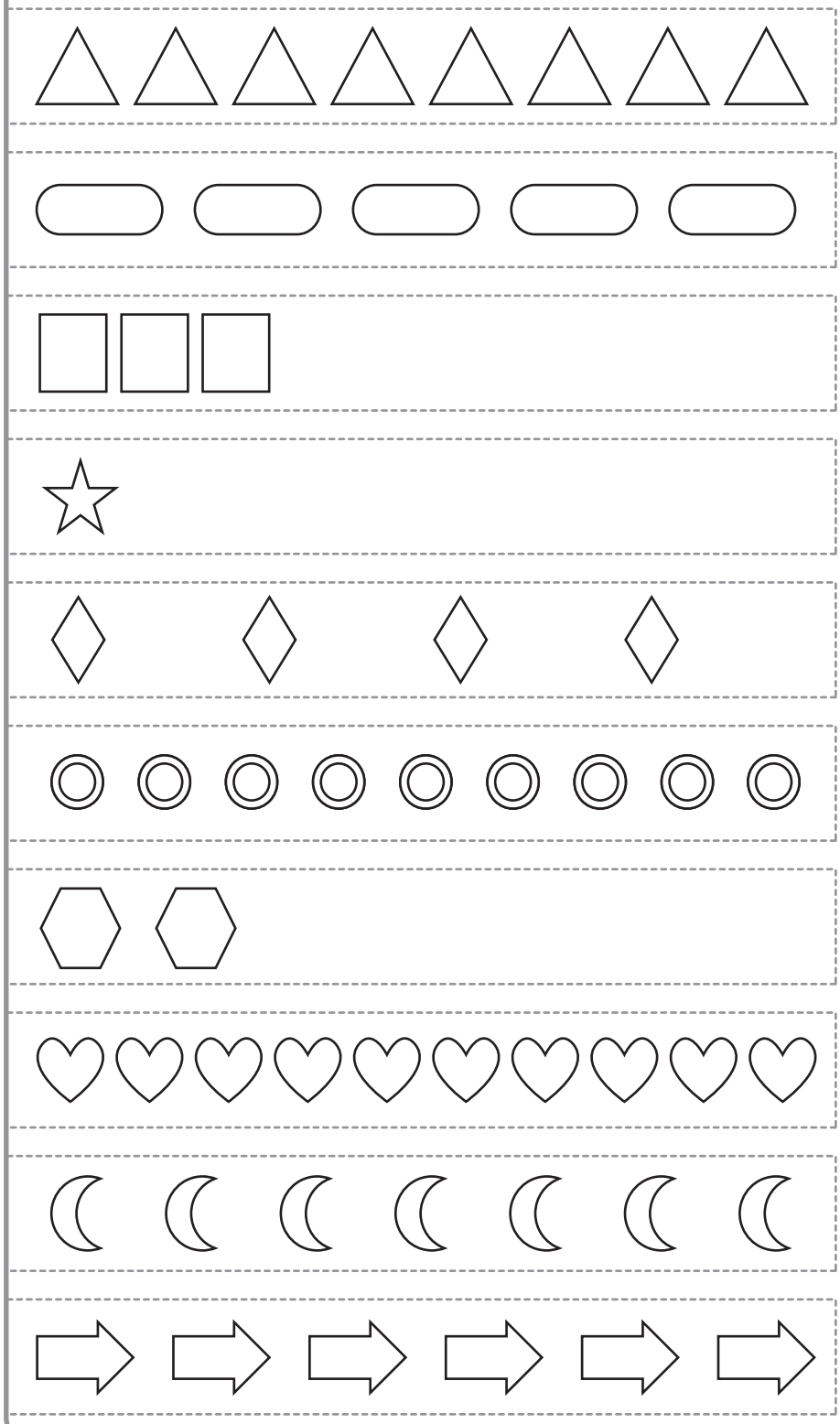

5

9

8

3

1

4

10

7

6

2

Name: _____ Date: _____

Count and write
the number of objects.

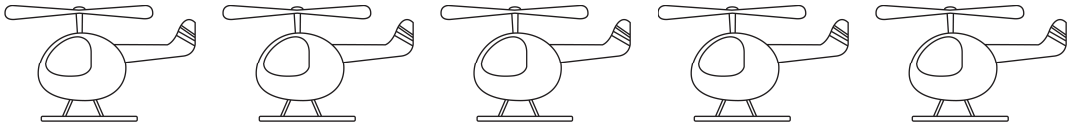

= ☐

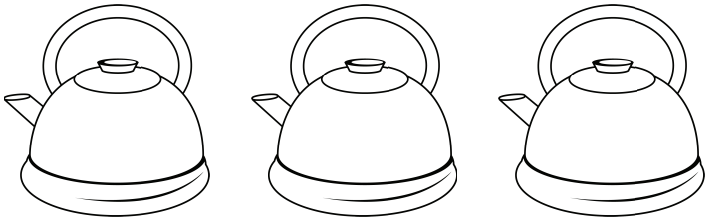

= ☐

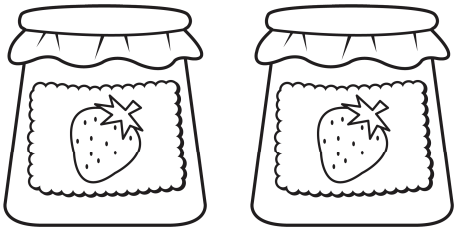

= ☐

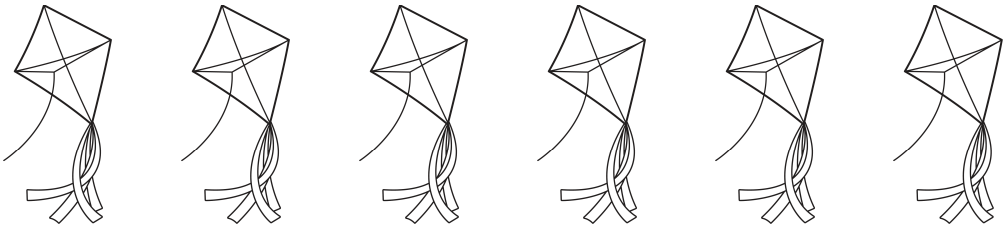

= ☐

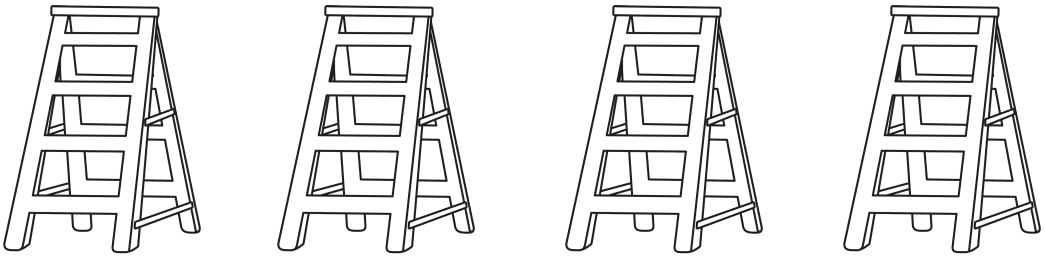

= ☐

Name: _____ Date: _____

Count and write the number of objects.

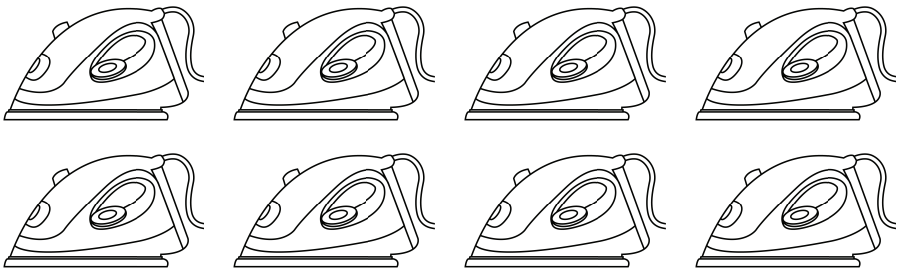

=

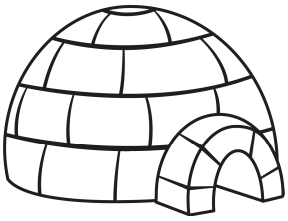

=

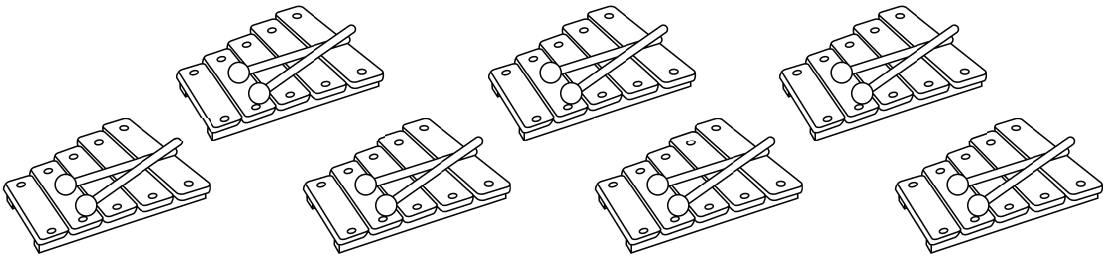

=

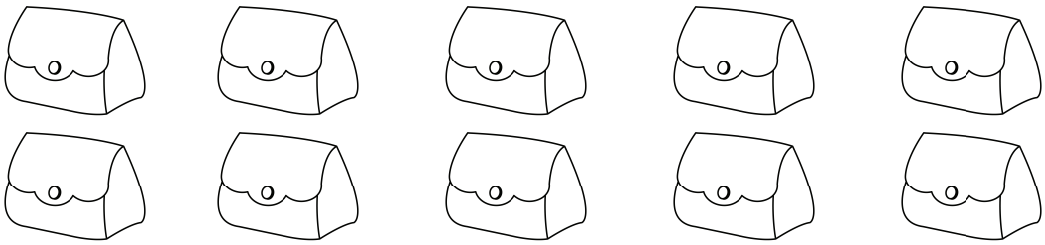

=

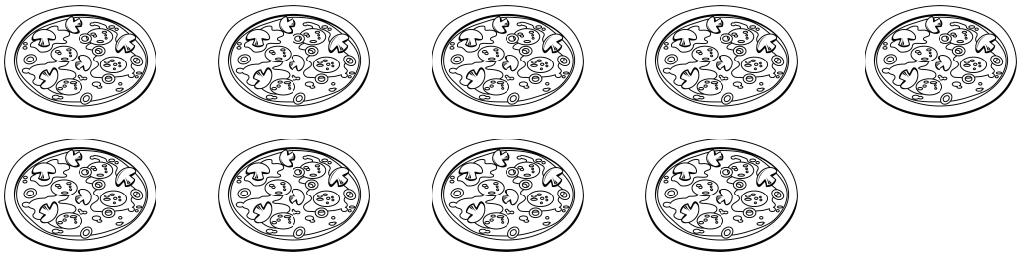

=

Name: _____ Date: _____

Color 5 leaves.

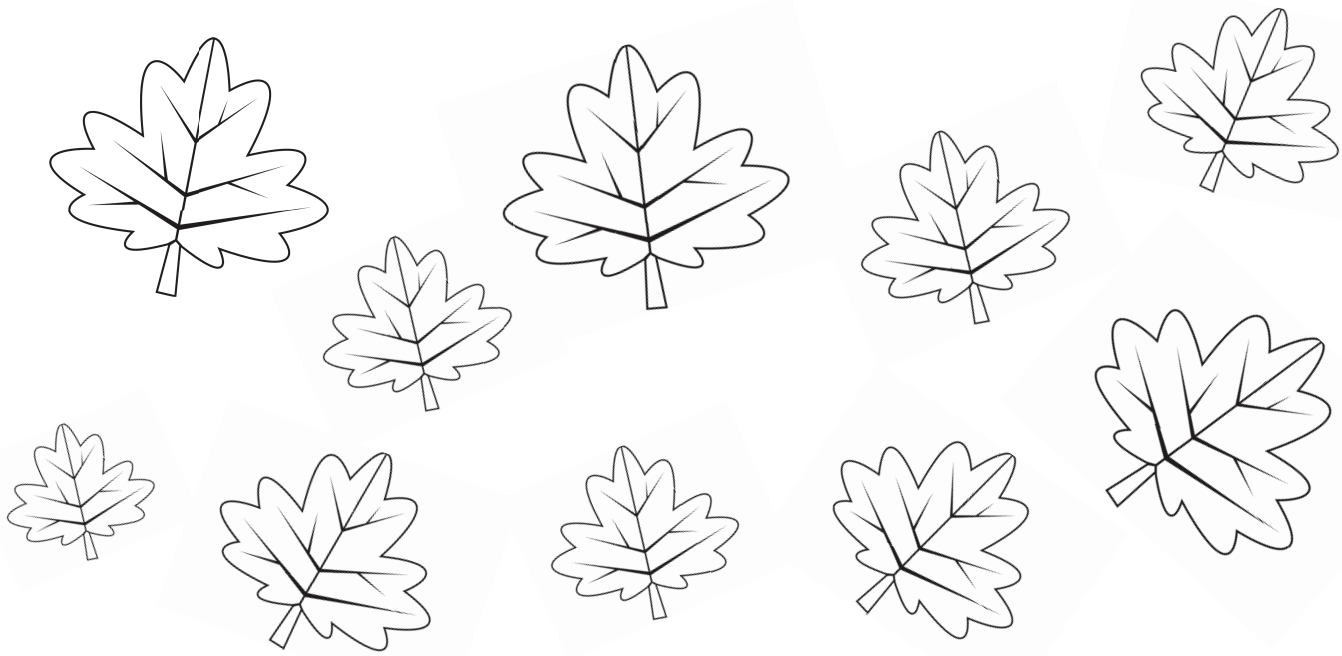

Color 7 rabbits.

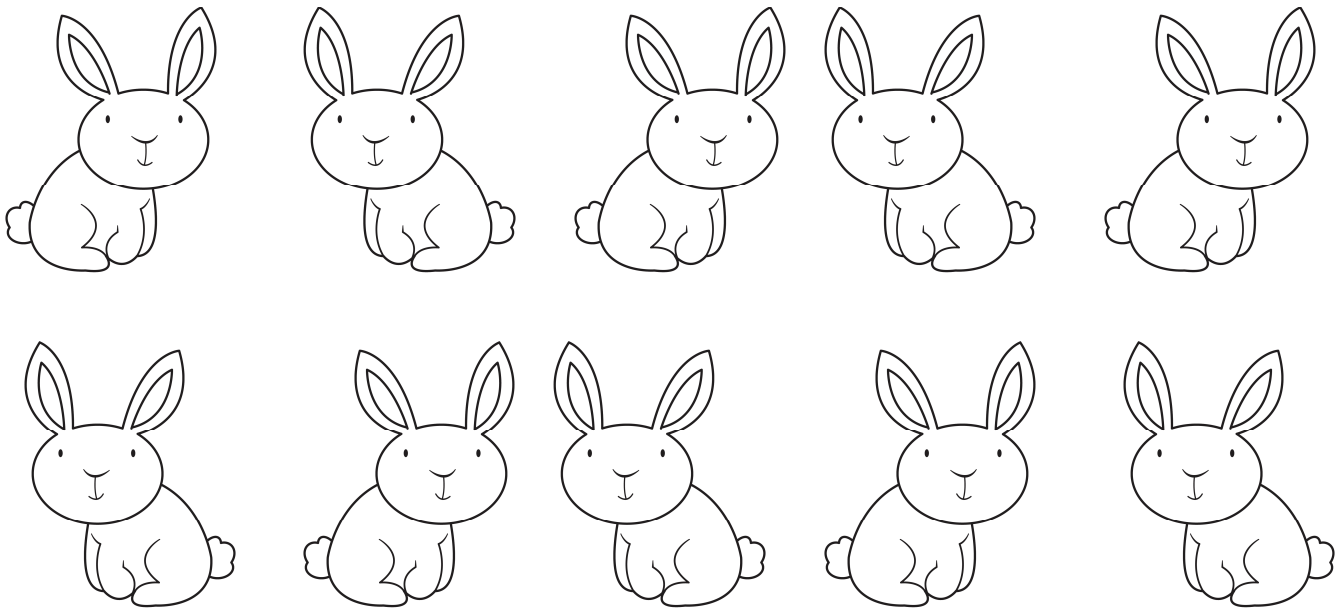

Name: _____ Date: _____

Color 8 fish.

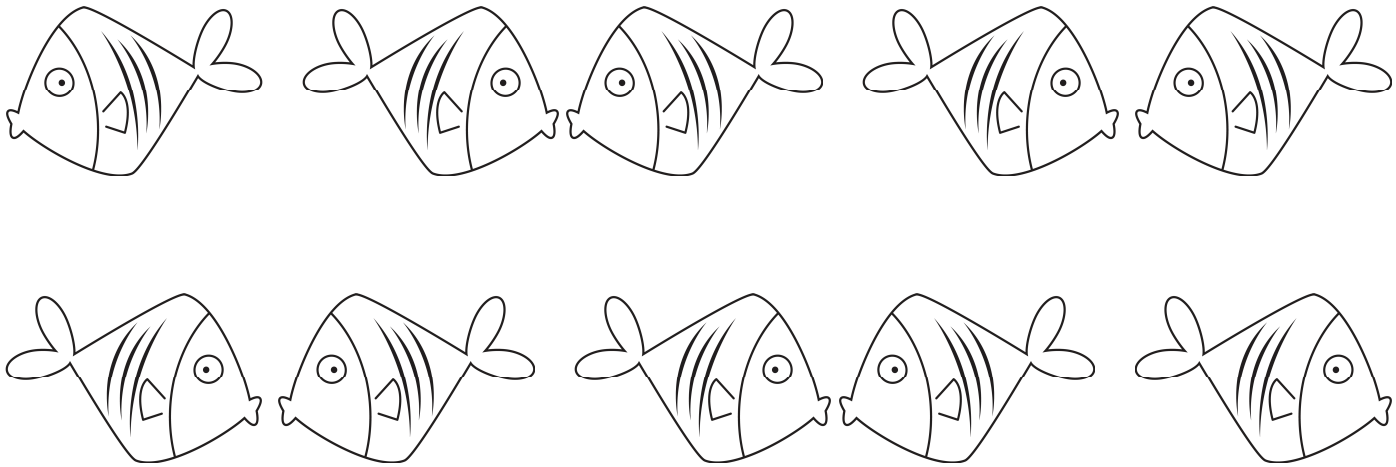

Color 3 lamps.

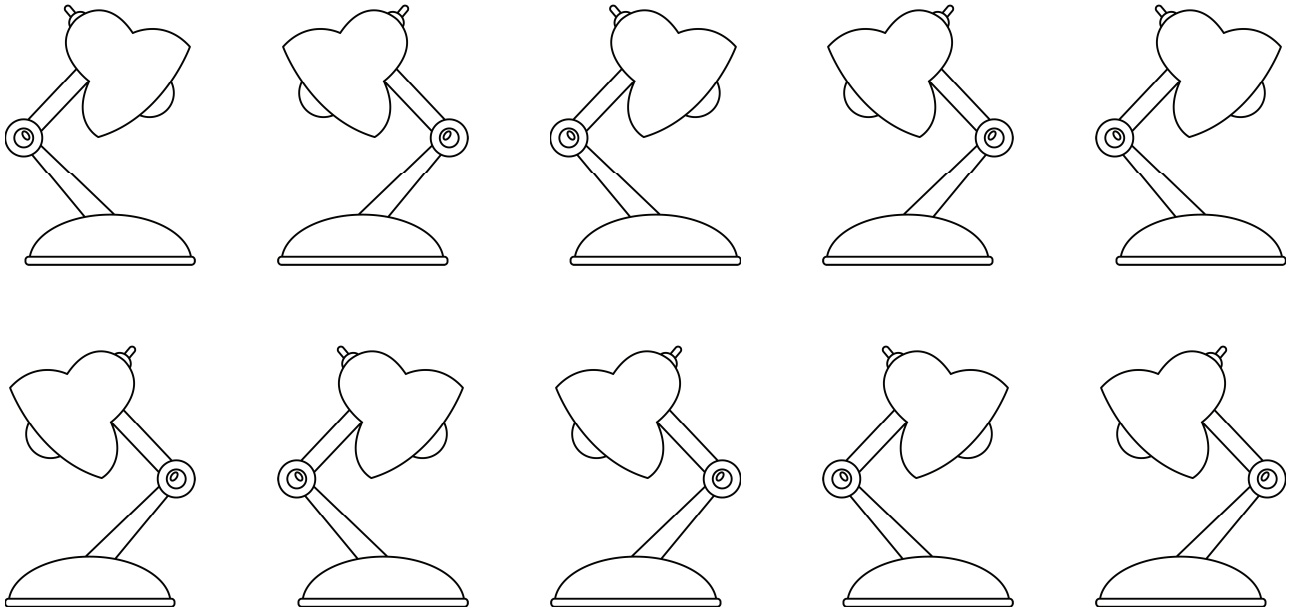

Name: _____ Date: _____

Color 10 apples.

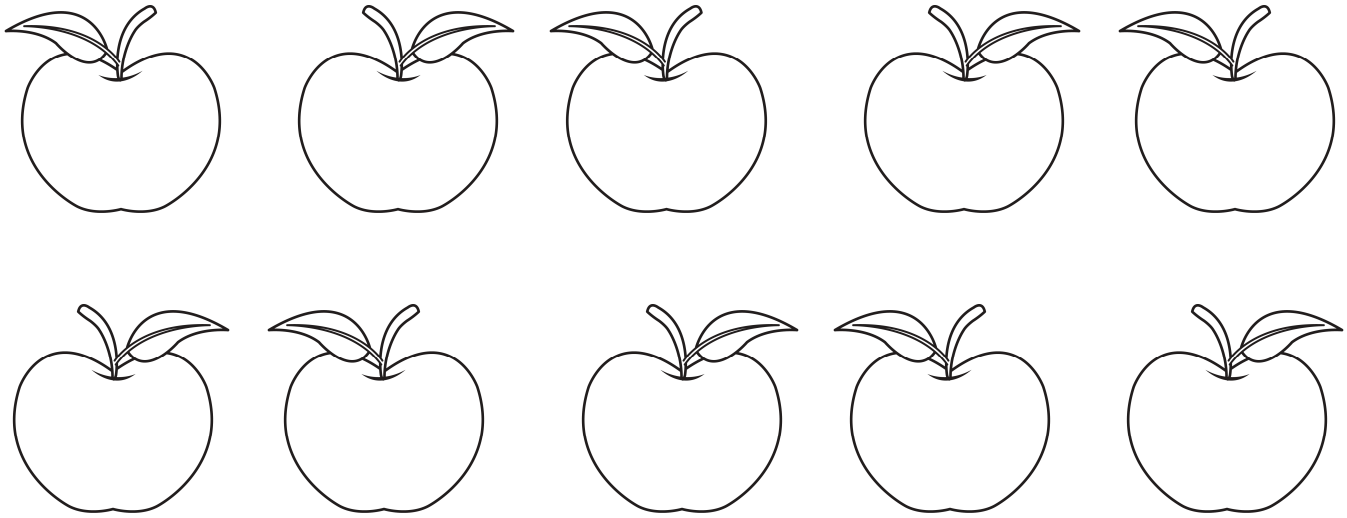

Color 6 anchors.

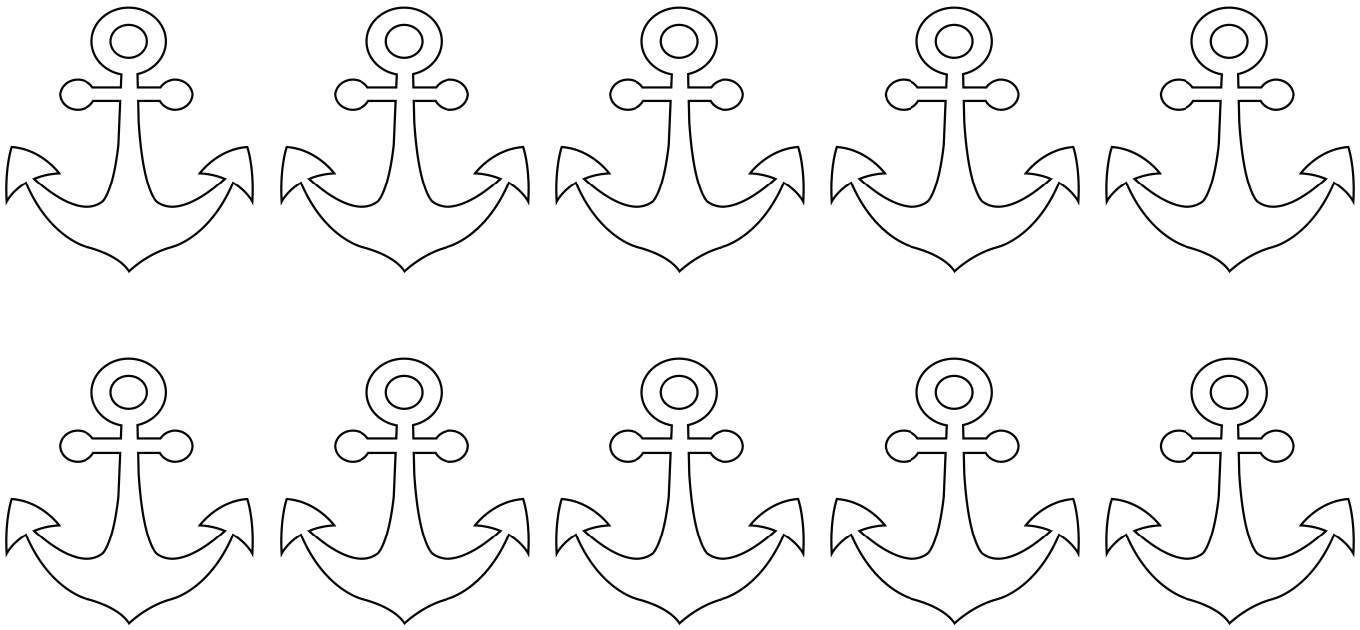

Name: _____ Date: _____

Color 2 airplanes.

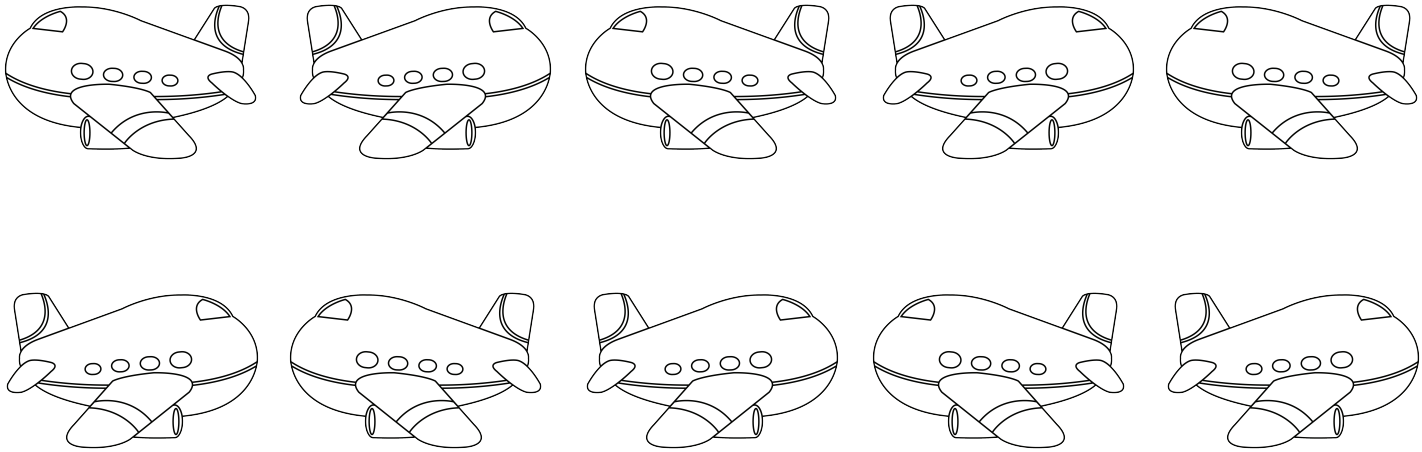

Color 7 axes.

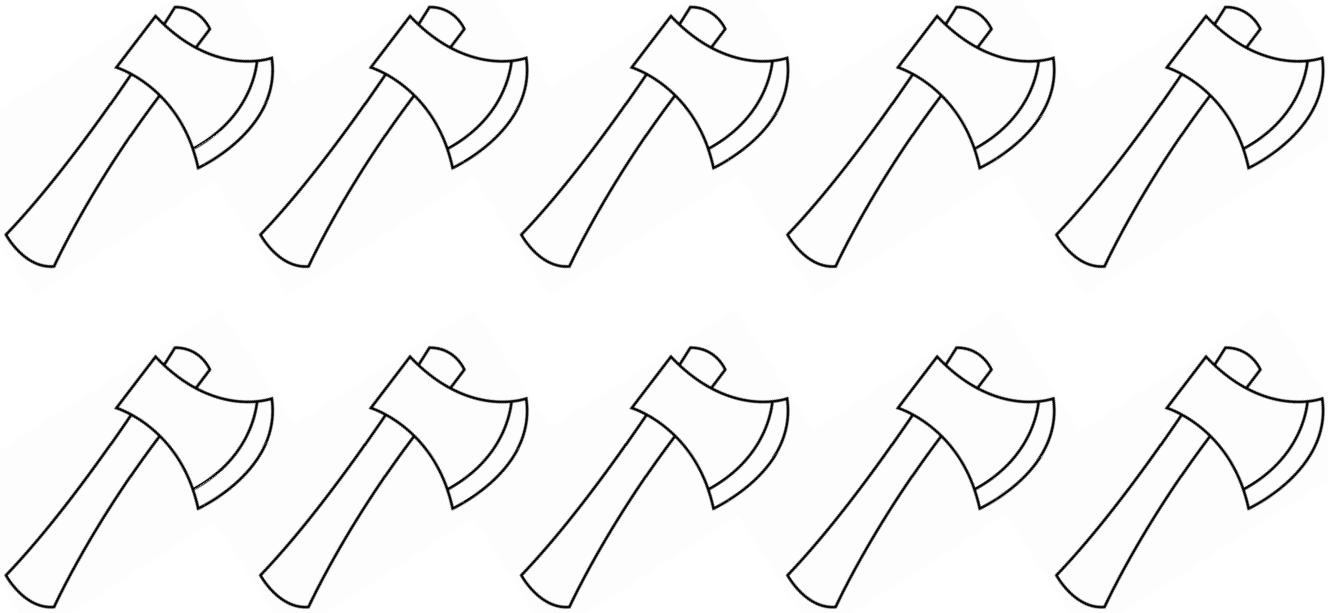

Name: _____ Date: _____

Color 1 banana.

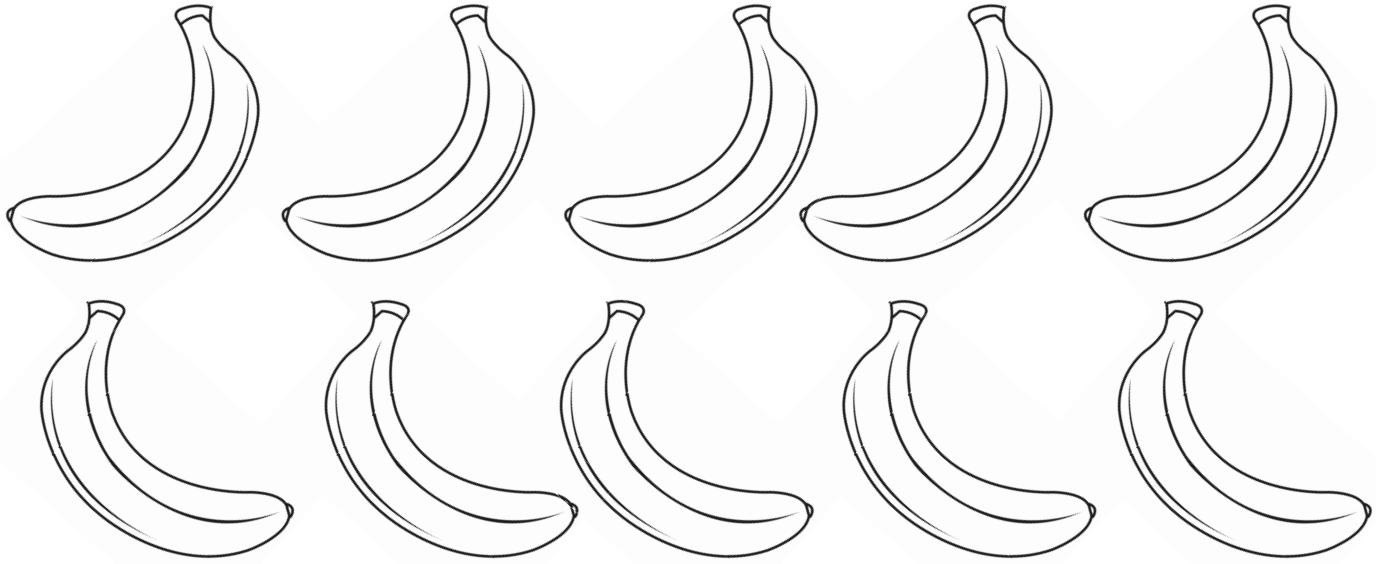

Color 9 dolphins.

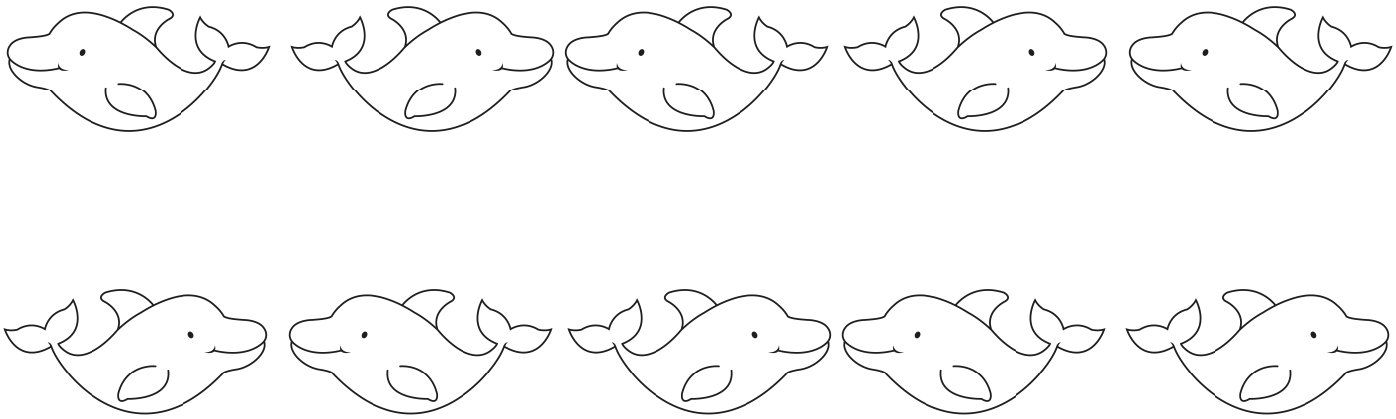

Name: _____ Date: _____

Count the stars and circle your answer.

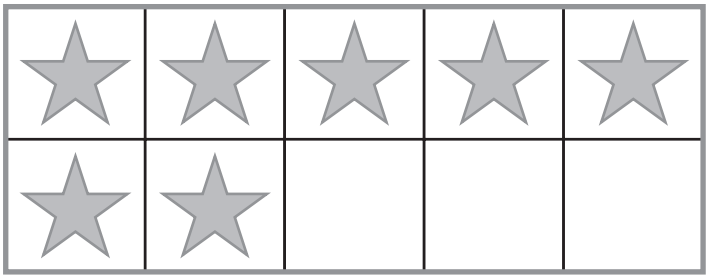

1 2 3 4 5

6 7 8 9 10

Count the elipses and circle your answer.

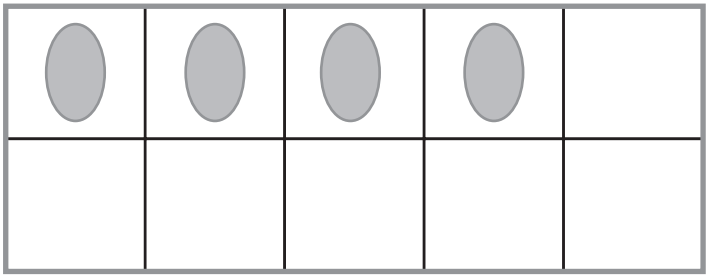

1 2 3 4 5

6 7 8 9 10

Count the hearts and circle your answer.

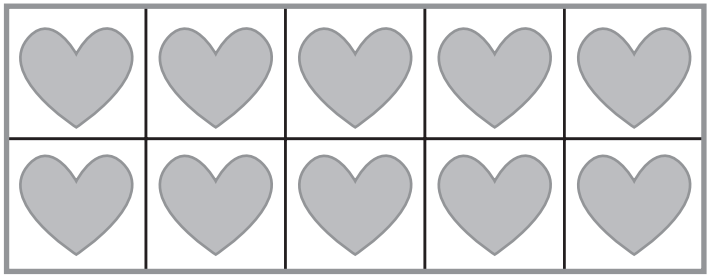

1 2 3 4 5

6 7 8 9 10

Name: _____ Date: _____

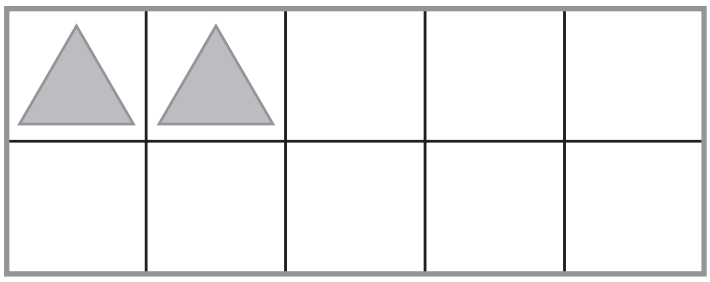

Count the triangles
and circle your answer.

1 2 3 4 5

6 7 8 9 10

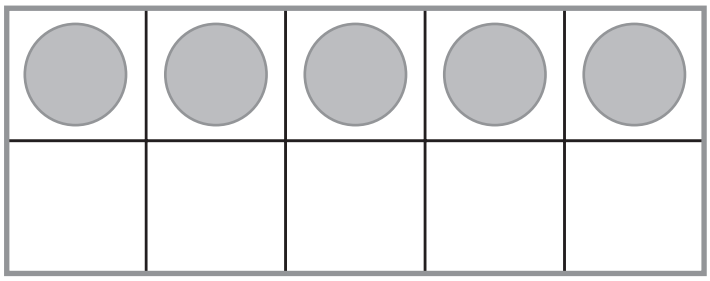

Count the circles
and circle your answer.

1 2 3 4 5

6 7 8 9 10

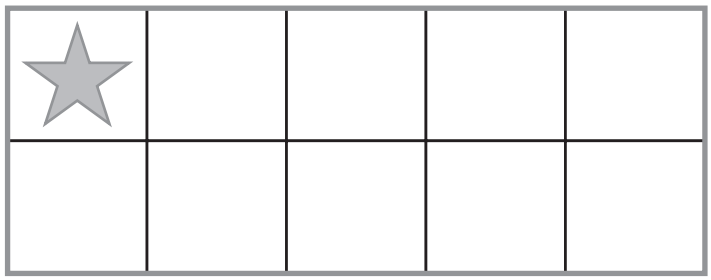

Count the hearts
and circle your answer.

1 2 3 4 5

6 7 8 9 10

Name: _____ Date: _____

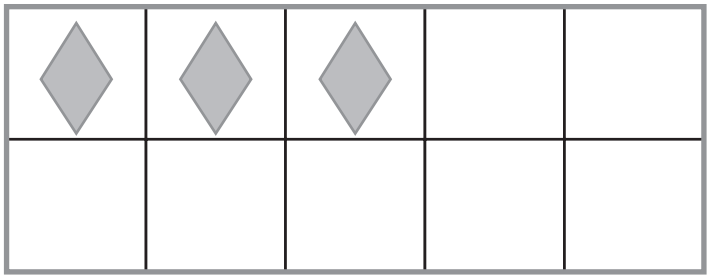

Count the diamonds
and circle your answer.

1 2 3 4 5

6 7 8 9 10

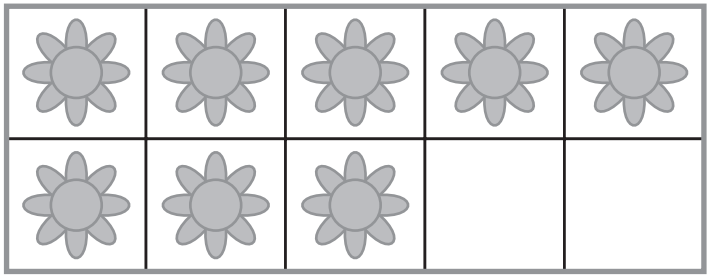

Count the flowers
and circle your answer.

1 2 3 4 5

6 7 8 9 10

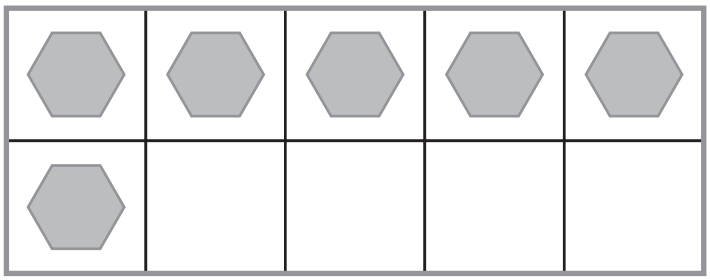

Count the hexagons
and circle your answer.

1 2 3 4 5

6 7 8 9 10

Name: _____ Date: _____

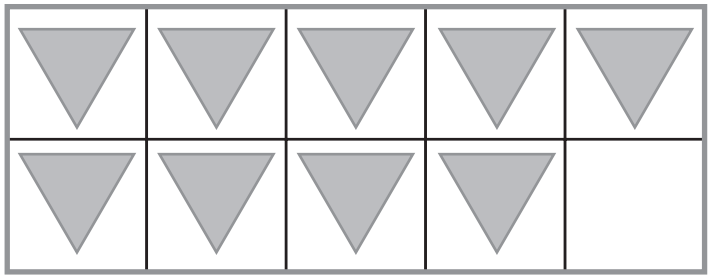

Count the triangles
and circle your answer.

1 2 3 4 5

6 7 8 9 10

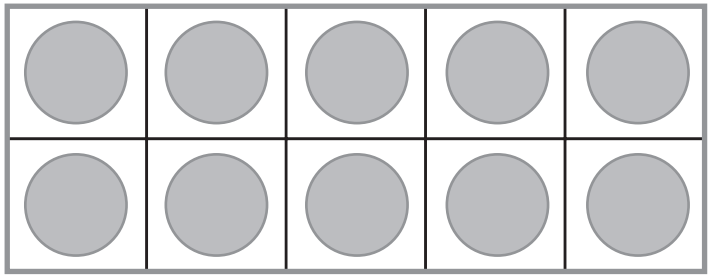

Count the elipses
and circle your answer.

1 2 3 4 5

6 7 8 9 10

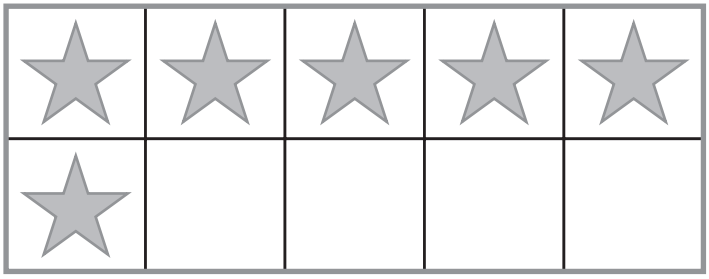

Count the hearts
and circle your answer.

1 2 3 4 5

6 7 8 9 10

Name: _____ Date: _____

Fill in the missing numbers.

1 2 ☐ 4 5 6

3 ☐ 5 ☐ 7 8

3 ☐ 6 7 8 9

2 3 ☐ 5 6 ☐

5 6 ☐ 8 9 10

Name: _____ Date: _____

Fill in the missing numbers.

	2		4	5	6
1		3	4	5	6
	6	7		9	10
4	5	6	7	8	
5	6	7		9	10

Name: _____ Date: _____

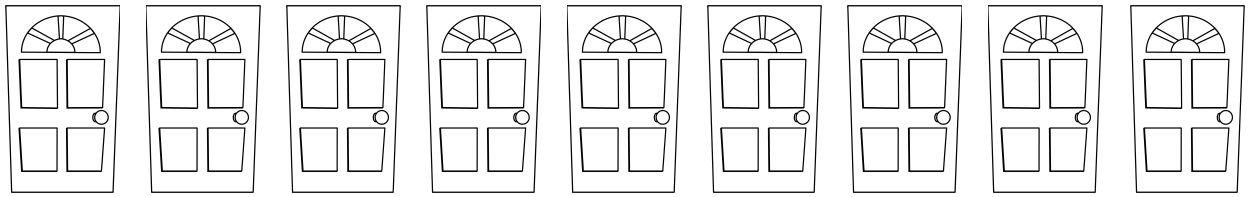

Count the doors.

Which group has **one more**?
Circle your answer.

A) 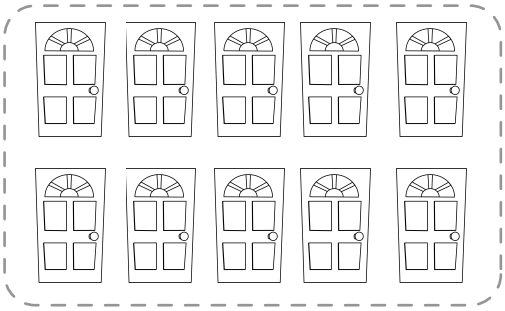

B) 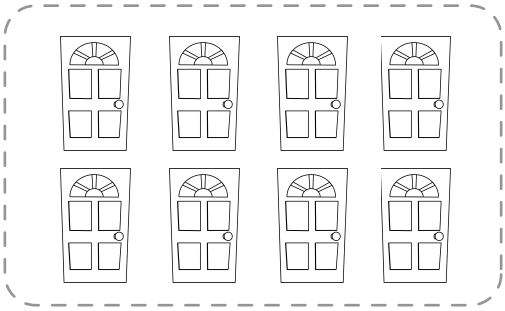

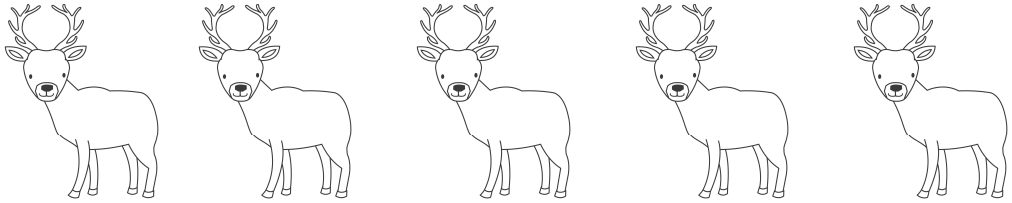

Count the deer.

Which group has **one more**?
Circle your answer.

A) 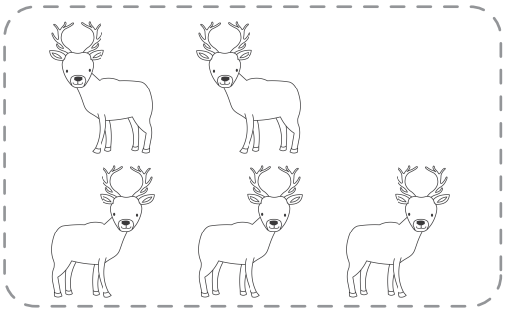

B) 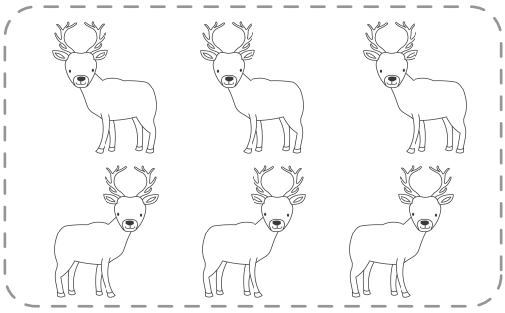

Name: _____ Date: _____

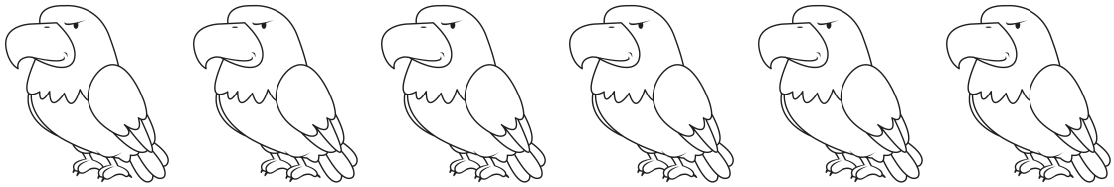

Count the eagles.

Which group has **one more**?
Circle your answer.

A)

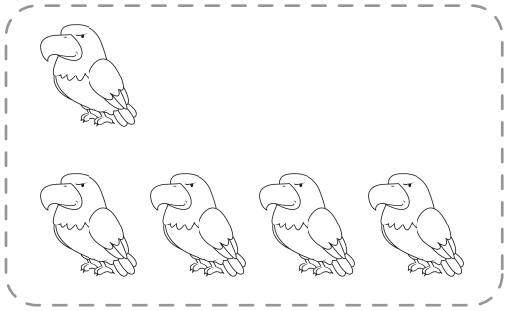

B)

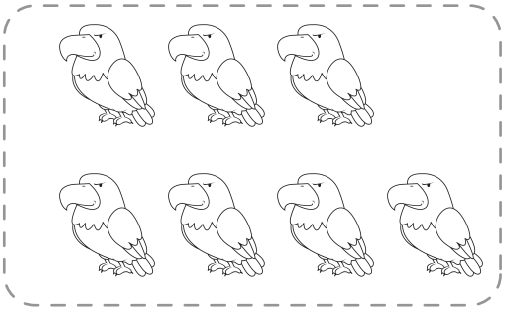

Count the eggs.

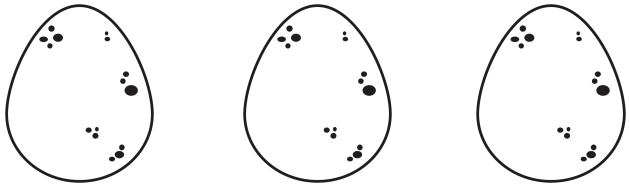

Which group has **one more**?
Circle your answer.

A)

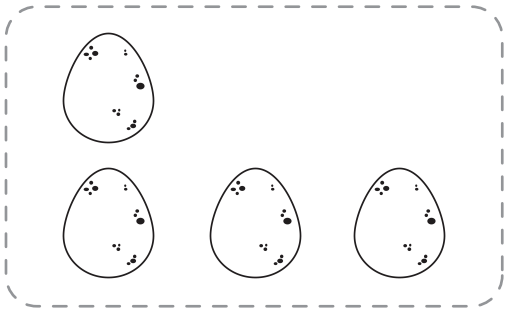

B)

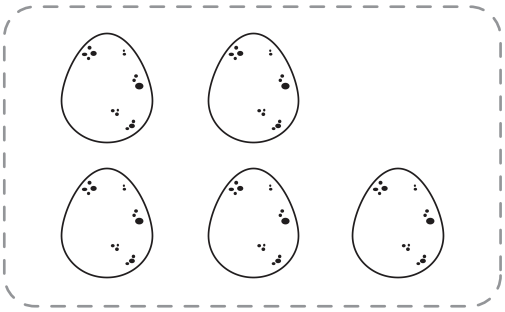

Name: _____ Date: _____

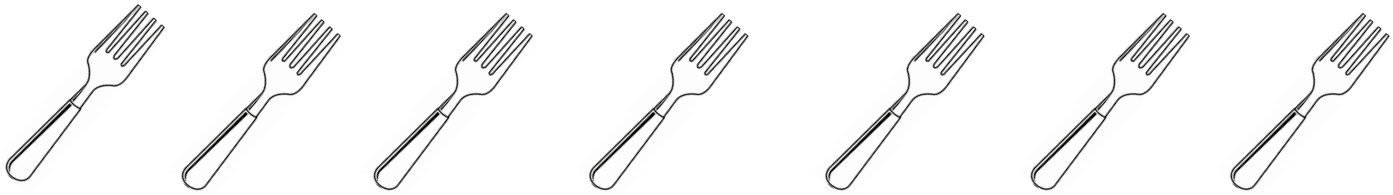

Count the forks.

Which group has **one less**?
Circle your answer.

A) 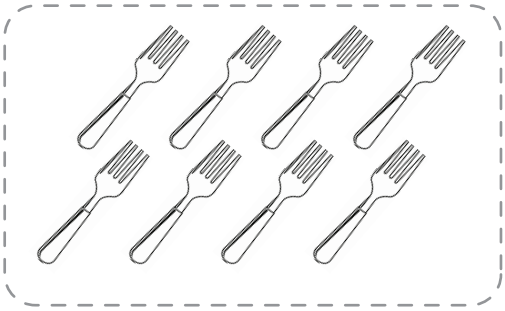

B) 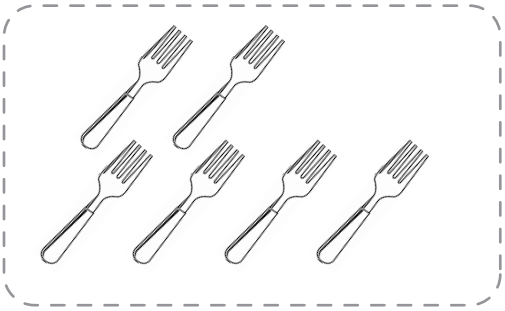

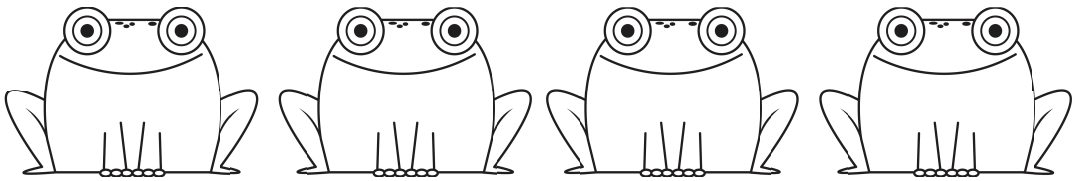

Count the frogs.

Which group has **one less**?
Circle your answer.

A) 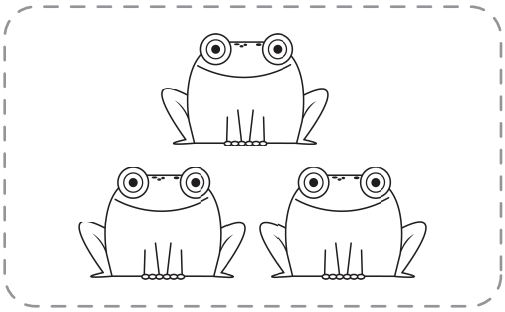

B) 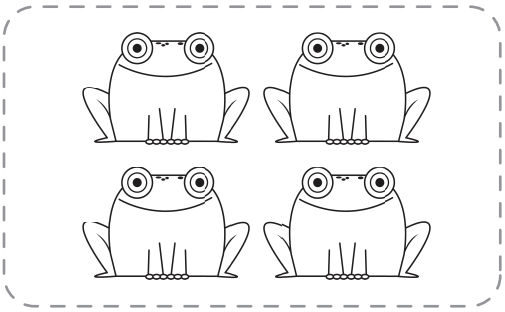

Name: _____ Date: _____

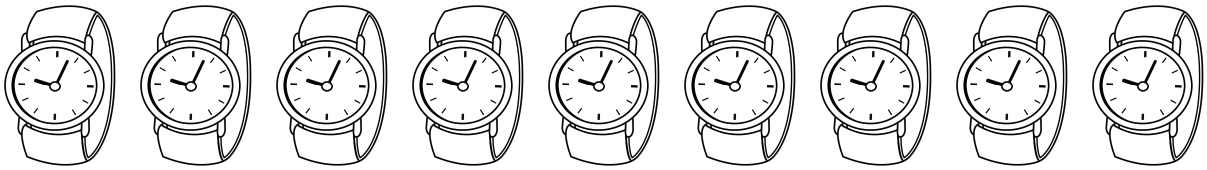

Count the watches.

Which group has **one less**?
Circle your answer.

A) 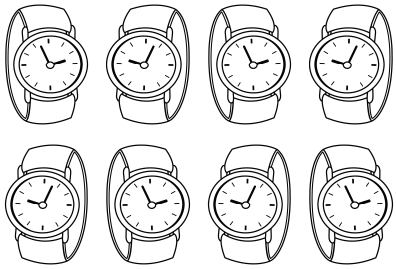

B) 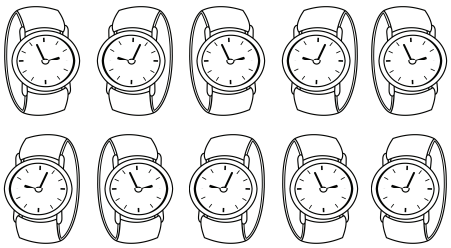

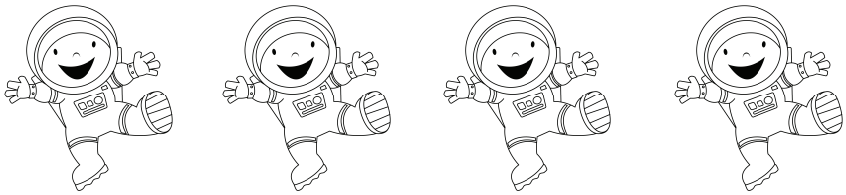

Count the astronauts.

Which group has **one less**?
Circle your answer.

A) 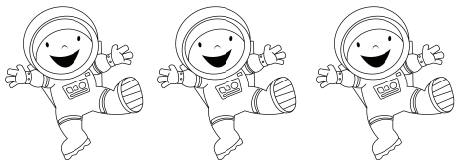

B) 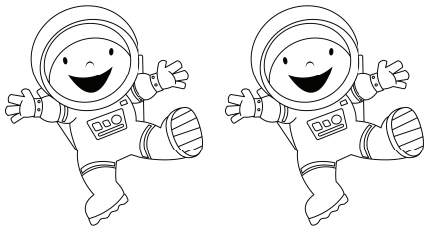

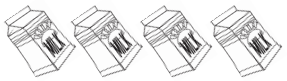

Count the objects
and circle the correct number.

1 2 3 **4** 5
6 7 8 9 10

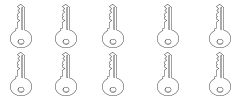

1 2 3 4 5
6 7 8 9 **10**

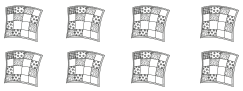

1 2 3 4 5
6 7 **8** 9 10

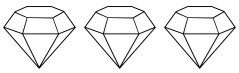

1 2 **3** 4 5
6 7 8 9 10

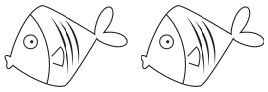

1 **2** 3 4 5
6 7 8 9 10

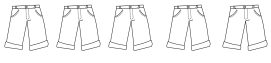

Count the objects
and circle the correct number.

1 2 3 4 **5**
6 7 8 9 10

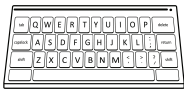

1 2 3 4 5
6 7 8 9 10

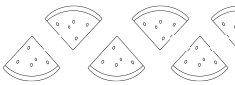

1 2 3 4 5
6 7 8 9 10

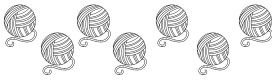

1 2 3 4 5
6 **7** 8 9 10

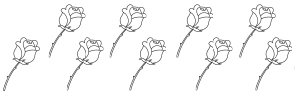

1 2 3 4 5
6 7 8 **9** 10

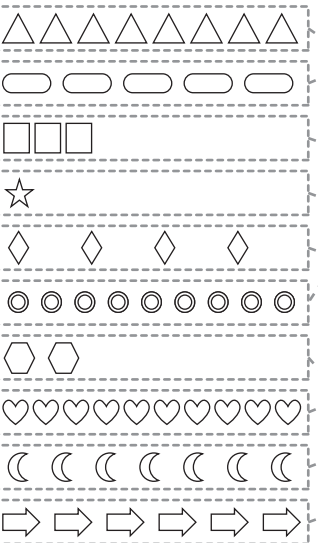

Count and match.

5
9
8
3
1
4
10
7
6
2

Count and write
the number of objects.

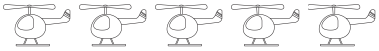

= 5

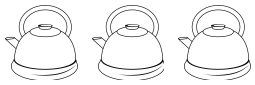

= 3

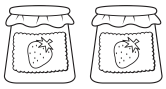

= 2

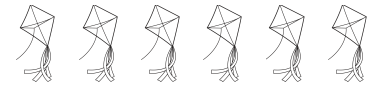

= 6

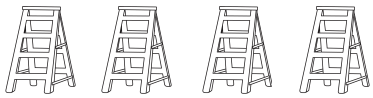

= 4

Count and write
the number of objects.

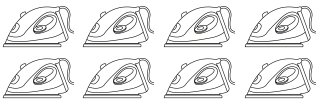

= 8

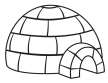

= 1

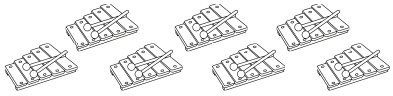

= 7

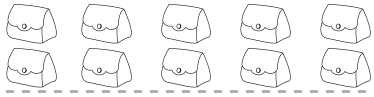

= 10

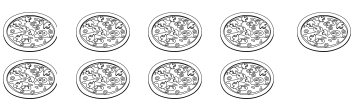

= 9

Color 5 leaves.

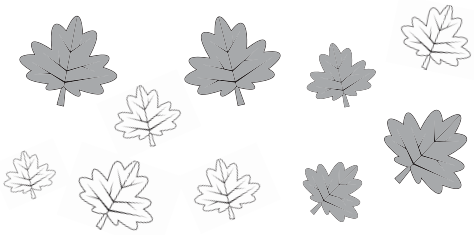

Color 7 rabbits.

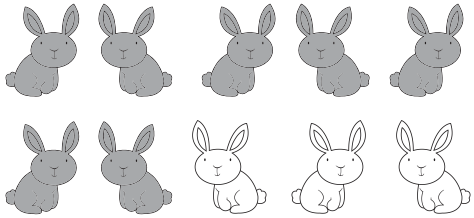

Color 8 fish.

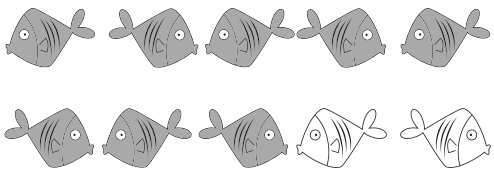

Color 10 apples.

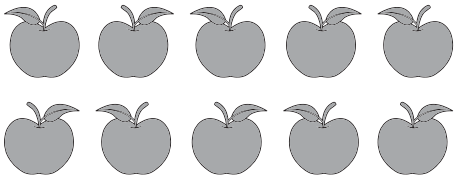

Color 3 lamps.

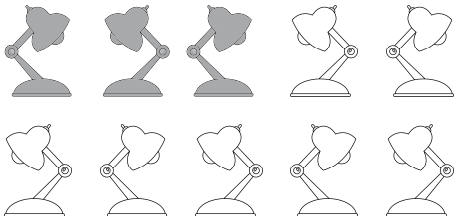

Color 6 anchors.

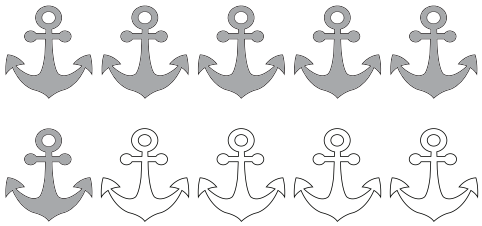

Color 2 airplanes.

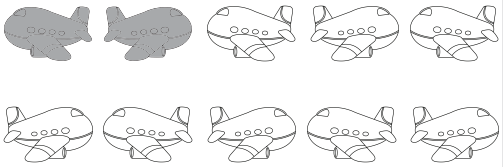

Color 1 banana.

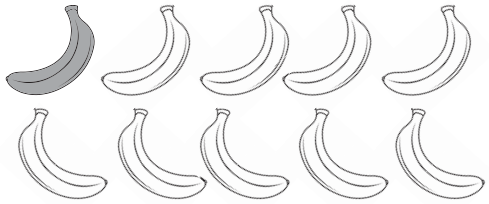

Color 7 axes.

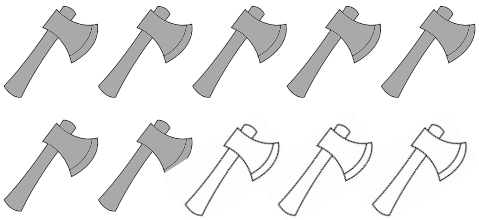

Color 9 dolphins.

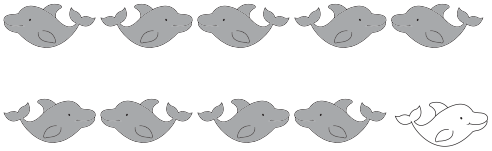

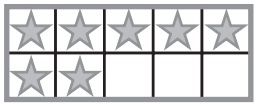

Count the stars
and circle your answer.

1 2 3 4 5
6 7 8 9 10

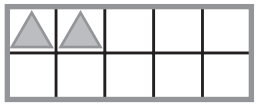

Count the triangles
and circle your answer.

1 2 3 4 5
6 7 8 9 10

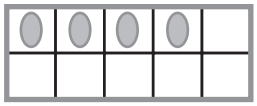

Count the elipses
and circle your answer.

1 2 3 4 5
6 7 8 9 10

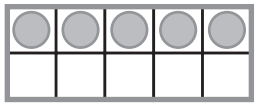

Count the circles
and circle your answer.

1 2 3 4 5
6 7 8 9 10

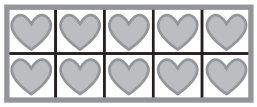

Count the hearts
and circle your answer.

1 2 3 4 5
6 7 8 9 10

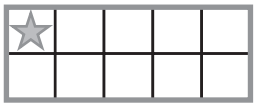

Count the hearts
and circle your answer.

1 2 3 4 5
6 7 8 9 10

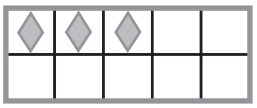

Count the diamonds
and circle your answer.

1 2 3 4 5
6 7 8 9 10

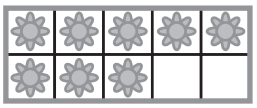

Count the flowers
and circle your answer.

1 2 3 4 5
6 7 8 9 10

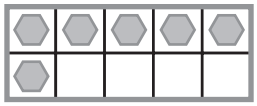

Count the hexagons
and circle your answer.

1 2 3 4 5
6 7 8 9 10

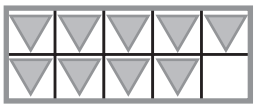

Count the triangles
and circle your answer.

1 2 3 4 5
6 7 8 9 10

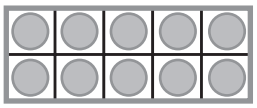

Count the elipses
and circle your answer.

1 2 3 4 5
6 7 8 9 10

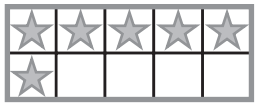

Count the hearts
and circle your answer.

1 2 3 4 5
6 7 8 9 10

Fill in the missing numbers.

1 2 [3] 4 5 6

3 [4] 5 [6] 7 8

3 [5] 6 7 8 9

2 3 [4] 5 6 [7]

5 6 [7] 8 9 10

Fill in the missing numbers.

[1] 2 [3] 4 5 6

1 [2] 3 4 5 6

[5] 6 7 [8] 9 10

4 5 6 7 8 [9]

5 6 7 [8] 9 [10]

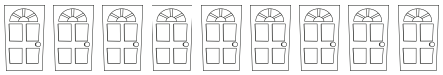

Count the doors.

Which group has **one more**?
Circle your answer.

A) 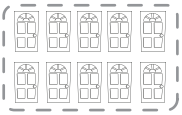

B) 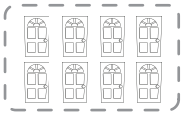

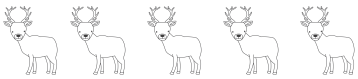

Count the deer.

Which group has **one more**?
Circle your answer.

A) 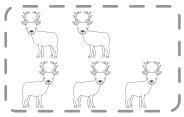

B) 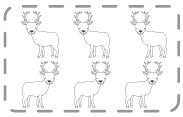

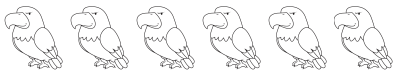

Count the eagles.

Which group has **one more**?
Circle your answer.

A) 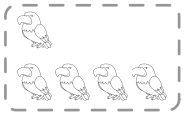

B) 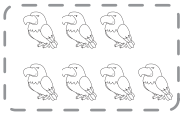

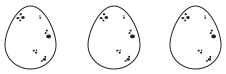

Count the eggs.

Which group has **one more**?
Circle your answer.

A) 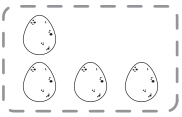

B) 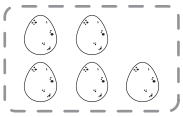

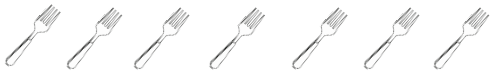

Count the forks.

Which group has **one less**?
Circle your answer.

A) 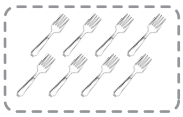

B) 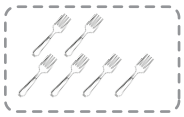

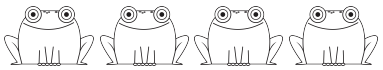

Count the frogs.

Which group has **one less**?
Circle your answer.

A) 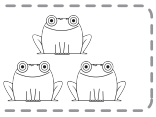

B) 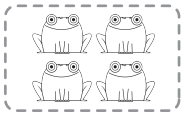

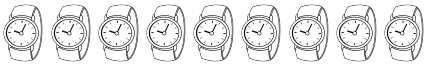

Count the watches.

Which group has **one less**?
Circle your answer.

A) 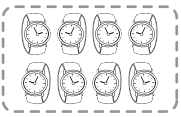

B) 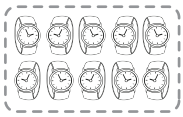

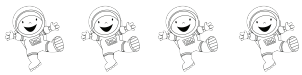

Count the astronauts.

Which group has **one less**?
Circle your answer.

A) 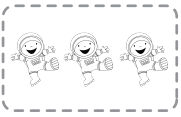

B) 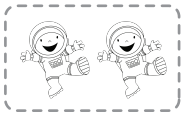

Thank you for your purchase!

All pages in this digital product are copyrighted.

You may not sell this file, or sell printed copies of this product.

You may not post this file online. This also means you may not host it on school servers.

(some examples; Amazon Inspire, class websites, your personal website...)

Copyright © Easy Peasy Learners

Clip Art Used in this resource

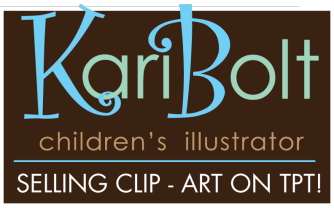

Kari Bolt Clip Art